# แบบฝึกนับเพิ่มทีละ 2

ชื่อ _____ ชั้น _____ เลขที่ _____ วันที่ _____ __/ 18 คะแนน

1)

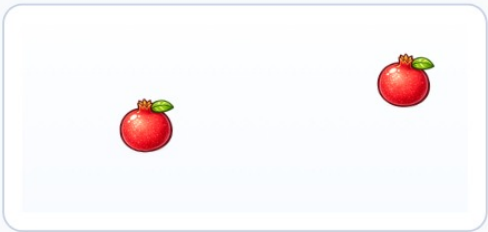

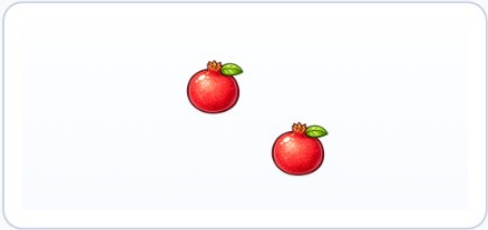

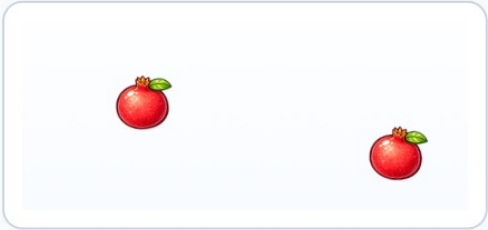

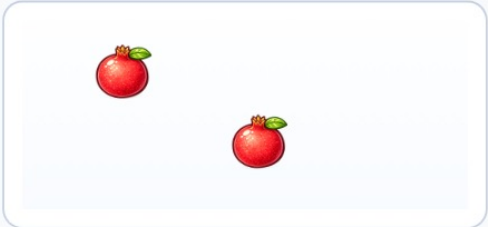

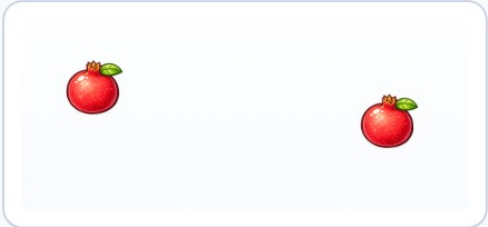

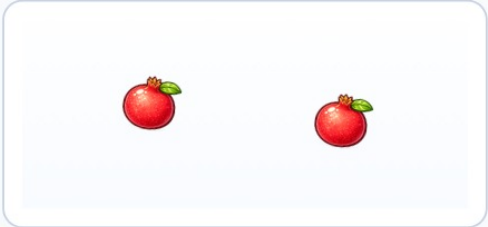

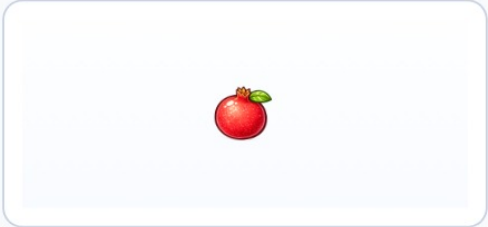

2)

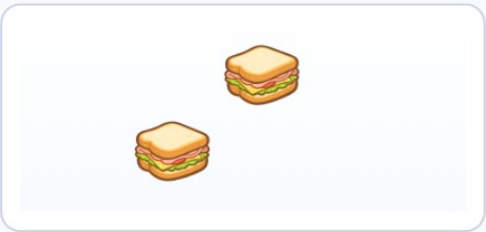

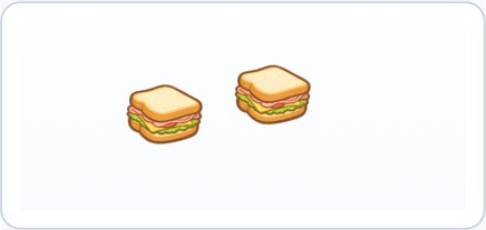

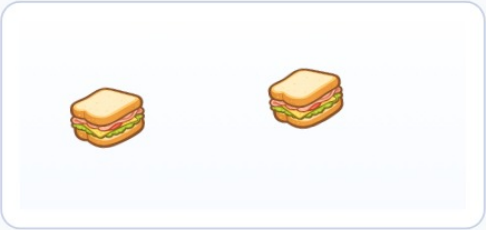

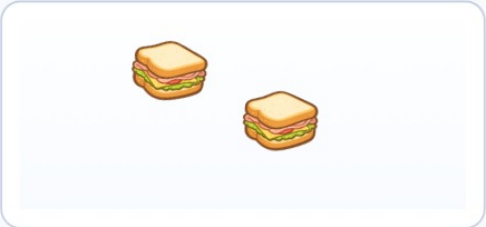

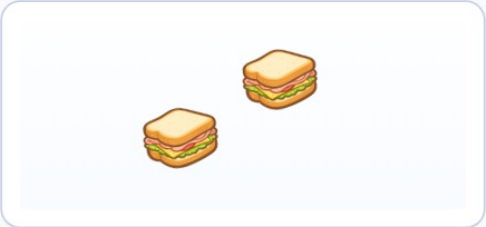

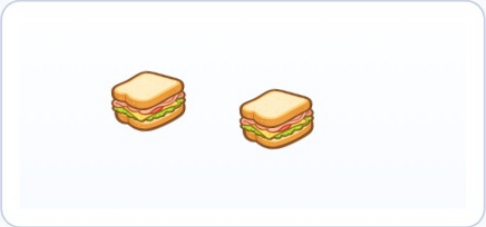

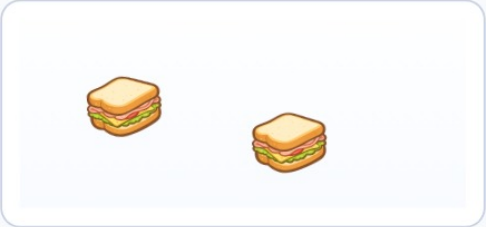

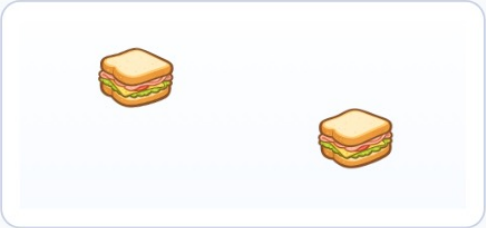

# แบบฝึกนับเพิ่มทีละ 2

ชื่อ _____ ชั้น _____ เลขที่ _____ วันที่ _____ __/ 18 คะแนน

11)

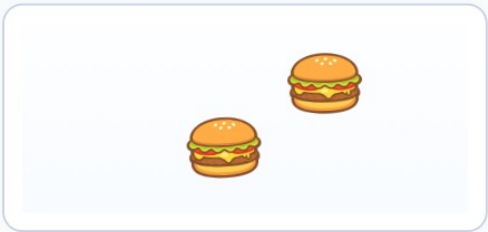

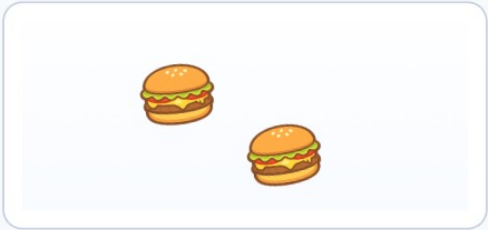

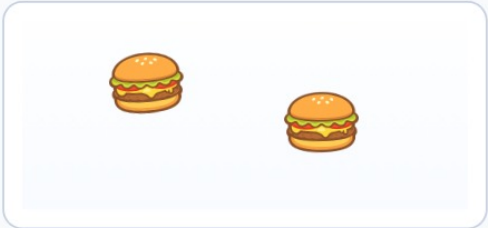

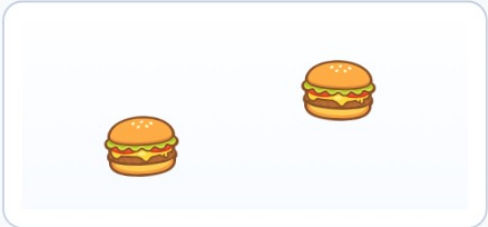

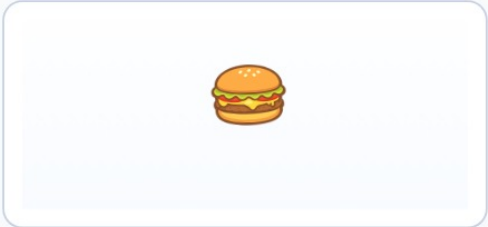

12)

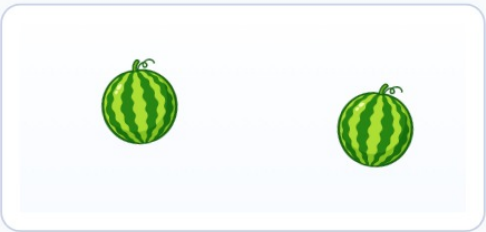

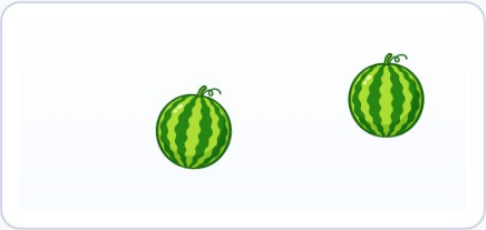

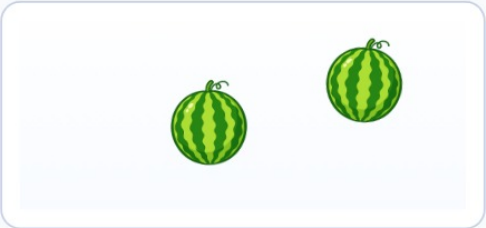

(3 × 2)

13)

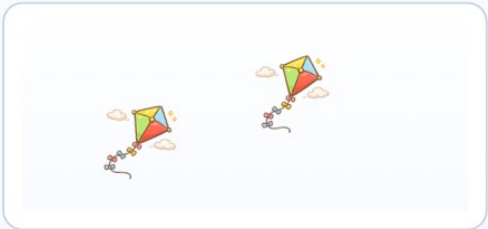

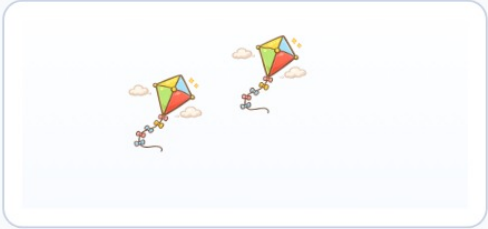

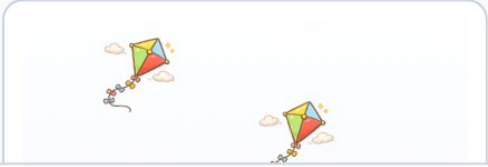

14)

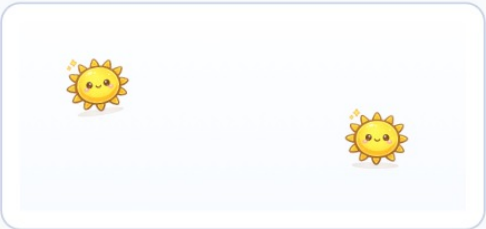

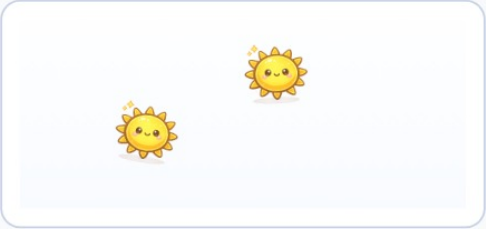

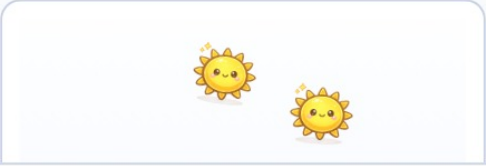

# เฉลยท้ายชุด

ชื่อ _____ ชั้น _____ เลขที่ _____ วันที่ _____ __/ 18 คะแนน

1)

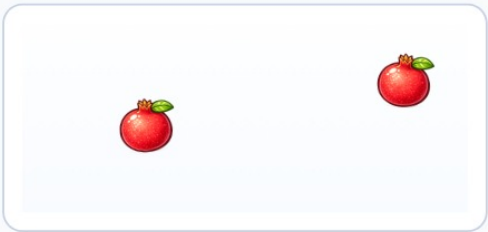

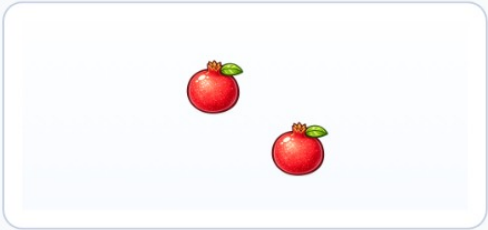

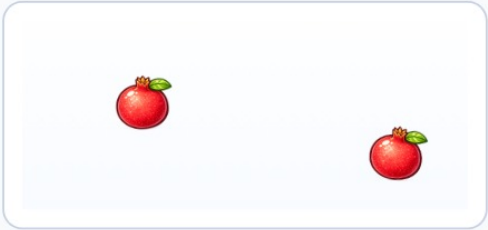

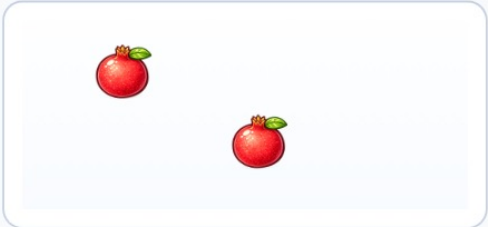

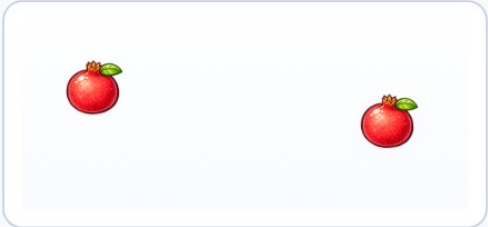

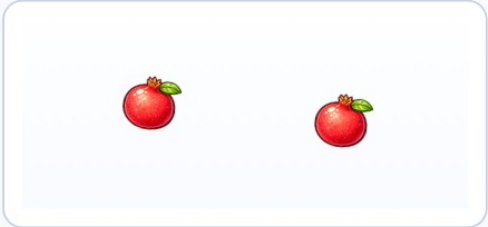

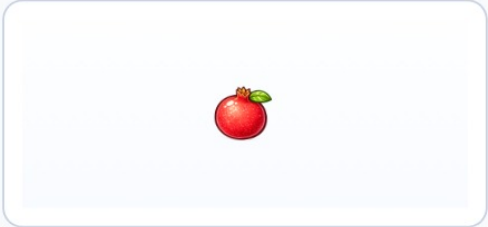

2)

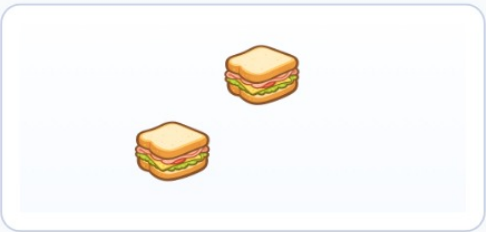

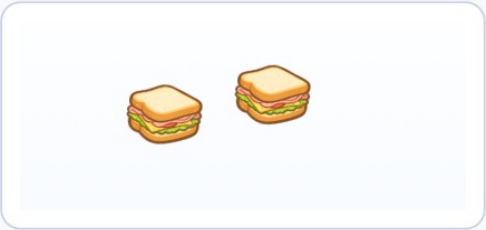

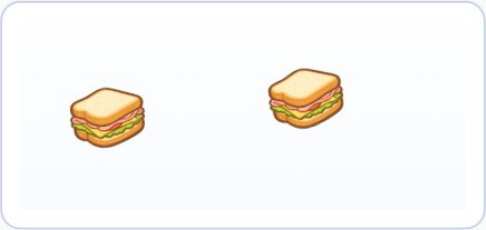

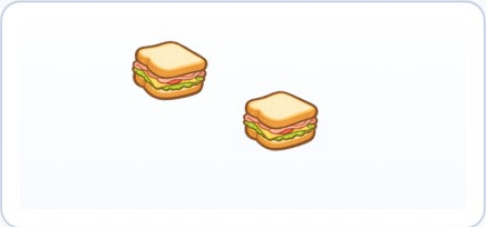

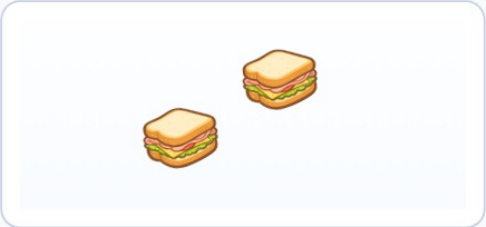

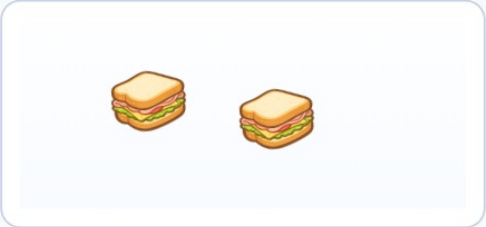

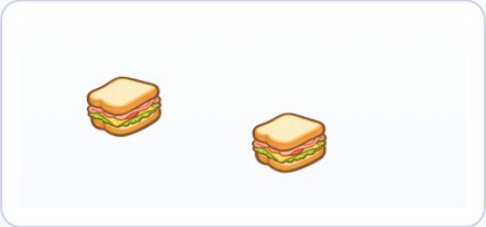

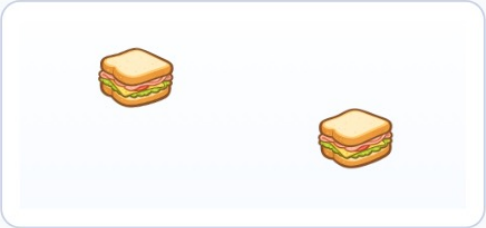

# เฉลยท้ายชุด

ชื่อ _____ ชั้น _____ เลขที่ _____ วันที่ _____ __/ 18 คะแนน

11)

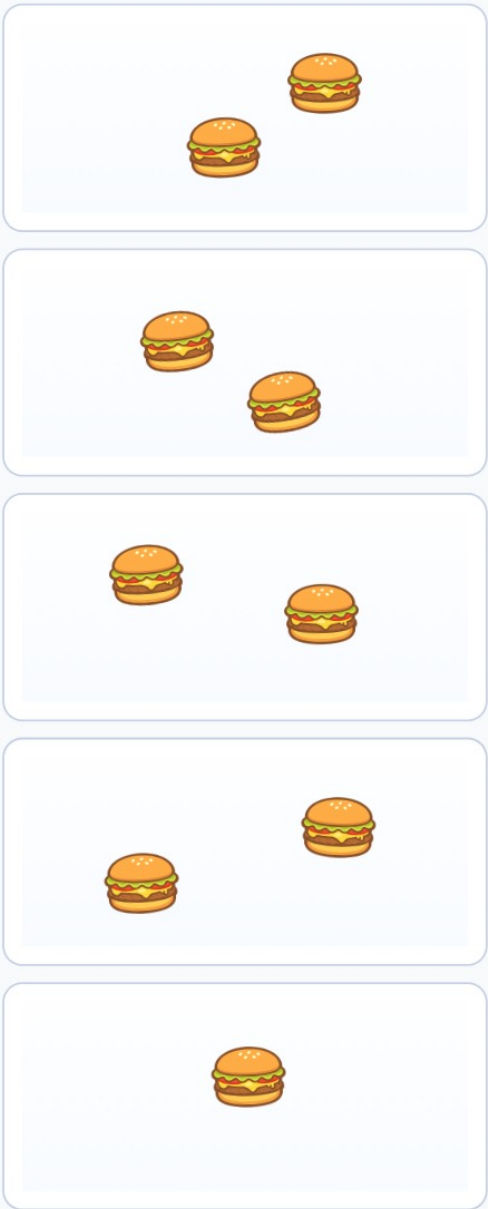

9

12)

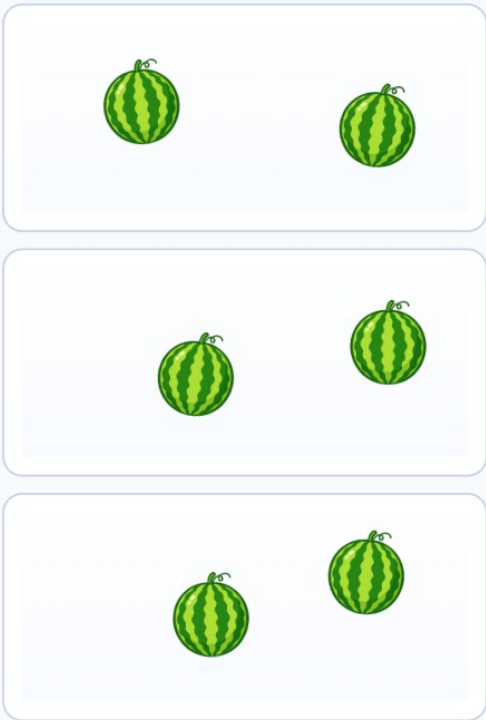

(3 × 2)

6

13)

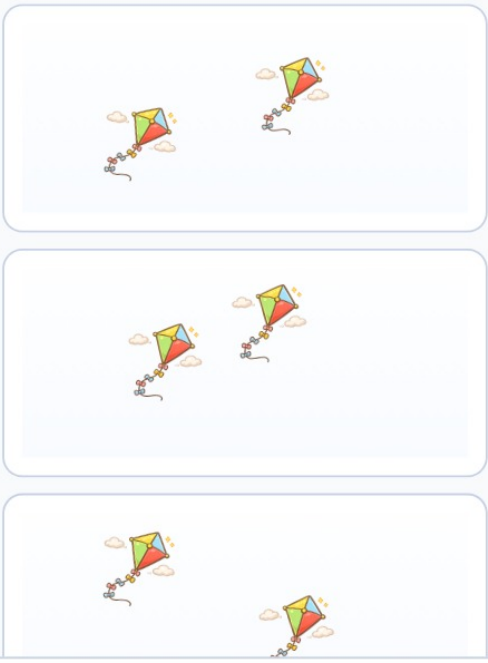

14)

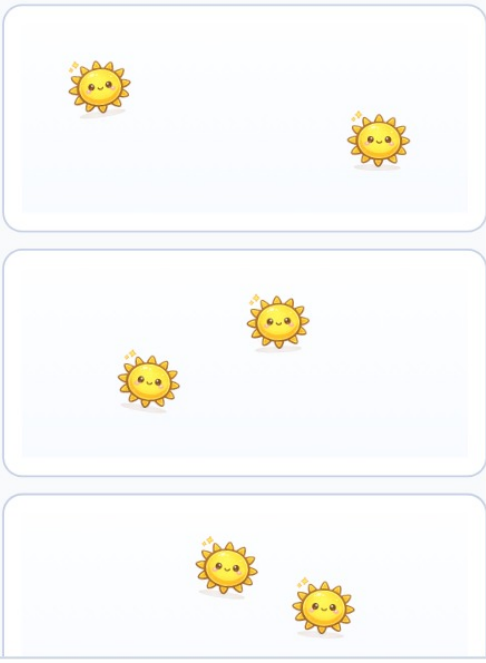